Gingerbread Themed Daily Math Sample

These files are copyright by 3Dinosaurs.com

Please DO

Download the files to your computers and print them off for personal or classroom use.
Give proper credit back to 3 Dinosaurs when blogging about our files.

You May Not

Sell or host these files anywhere.
Alter my files in any way.
Print off and sell them to others. This includes selling new or used.
Share in anyway with other people.

Please remember this is about being Honest.

If you have questions please contact me. Please don't assume that it is okay to do something because it was not listed

Thanks 3 Dinosaurs

Graphics: Purchased from Melonheadz Illustrations and Whimsy Clips

Created by Cassie @ 3Dinosaurs.com

Gingerbread Themed Daily Math

Name:_____

Created by Cassie @ 3Dinosaurs.com

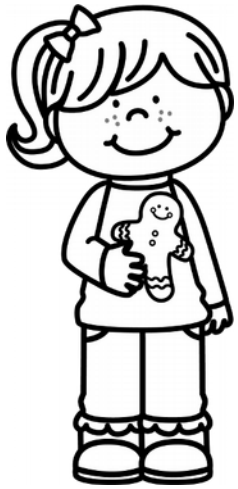

Answer the following questions.

27 kids are working gingerbread house at 9 tables. How many kids are at each table?

_____

___÷___ = ____

We baked 48 gingerbread men on 6 trays. How many are on each tray?

_____

___÷___ = ____

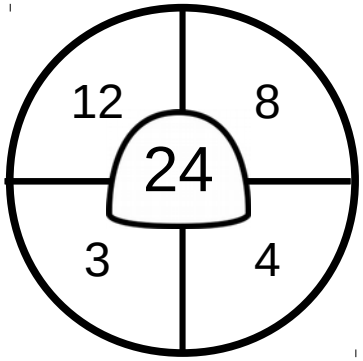

Color the factors that match the product on the gumdrop. Complete the math facts below.

___ x ___ = ___

___ x ___ = ___

___ ÷ ___ = ___

___ ÷ ___ = ___

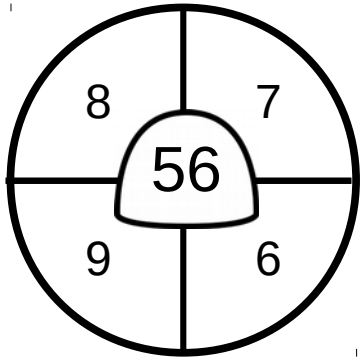

___ x ___ = ___

___ x ___ = ___

___ ÷ ___ = ___

___ ÷ ___ = ___

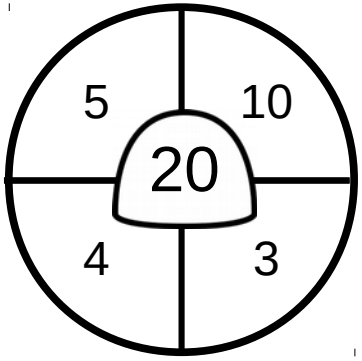

___ x ___ = ___

___ x ___ = ___

___ ÷ ___ = ___

___ ÷ ___ = ___

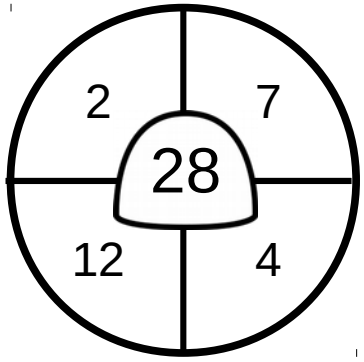

___ x ___ = ___

___ x ___ = ___

___ ÷ ___ = ___

___ ÷ ___ = ___